Spring progress check

Year 6

Mathematics

Paper 2: reasoning and problem solving

First name						
Middle name						
Last name						
Date of birth	Day		Month		Year	
Teacher						

This progress check has been designed by White Rose Maths.
For more information, please visit **whiteroseeducation.com**

ISBN 978-1-80478-024-4

White Rose MATHS

BLANK PAGE

Please do not write on this page.

© White Rose Education 2022

Instructions

You **may not** use a calculator to answer any questions in this paper.

Questions and answers

You have **50 minutes** to complete this paper.

Follow the instructions for each question.

Work as quickly and as carefully as you can.

If you need to do working out, you can use the space around the question.

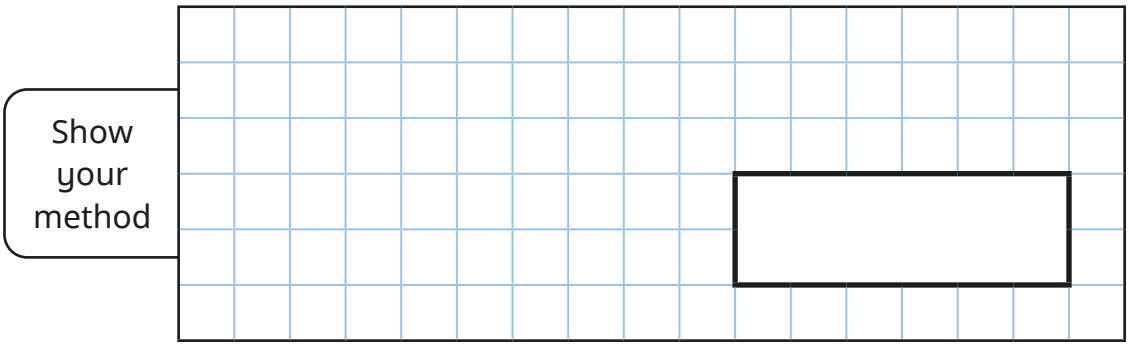

Some questions have a method box like this:

For these questions you may get a mark for showing your method.

If you cannot do one of the questions, **go on to the next one**.

You can come back to it later, if you have time.

If you finish before the end, **go back and check your work**.

Marks

The number under each line at the side of the page tells you the maximum number of marks for each question.

© White Rose Education 2022

1 Circle the greatest number.

6,000,000 **7,000,000** **5,500,000**

1 mark

2 25,379 people visited a zoo at the weekend.

13,450 were children.

The rest were adults.

How many were adults?

Show your method

1 mark

© White Rose Education 2022

3

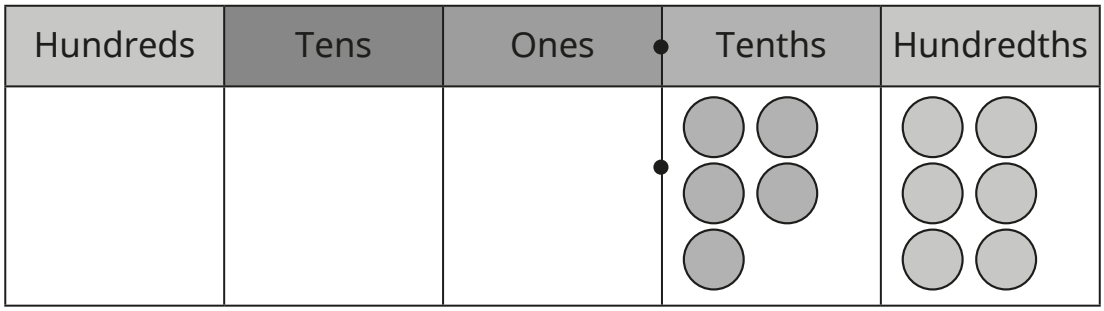

What number is **one hundred** times the size of 0.56?

1 mark

4

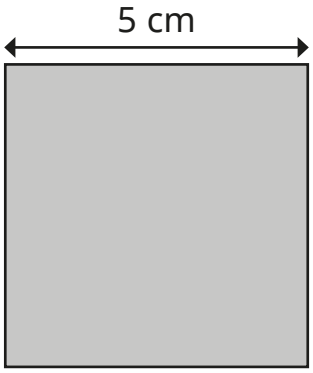

The sides of a square are 5 cm.

What is the **area** of the square?

cm²

1 mark

What is the **perimeter** of the square?

cm

1 mark

© White Rose Education 2022

5 Match the cards that show the same length.

500 m	0.5 m
15 mm	0.5 km
5 m	1.5 cm
500 mm	500 cm

3 marks

© White Rose Education 2022

6 For every 3 sweets that Eva has, Mo has 2 sweets.

They have 45 sweets altogether.

How many sweets do they each have?

Eva

Mo

2 marks

© White Rose Education 2022

7

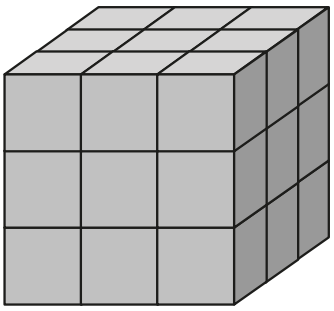

Ron builds a large cube using centimetre cubes.

He removes some of the centimetre cubes.

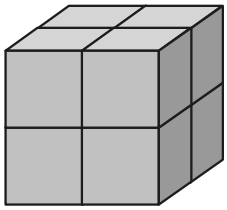

He now has this cube.

How many centimetre cubes has Ron removed?

1 mark

© White Rose Education 2022

8 Mo is thinking of a number.

His number:

- has 2 decimal places
- rounds to 4.7 to one decimal place

Circle the numbers that Mo could be thinking of.

4.71 **4.6** **4.731** **4.68** **4.75**

1 mark

What is the smallest possible number that Mo could be thinking of?

1 mark

9

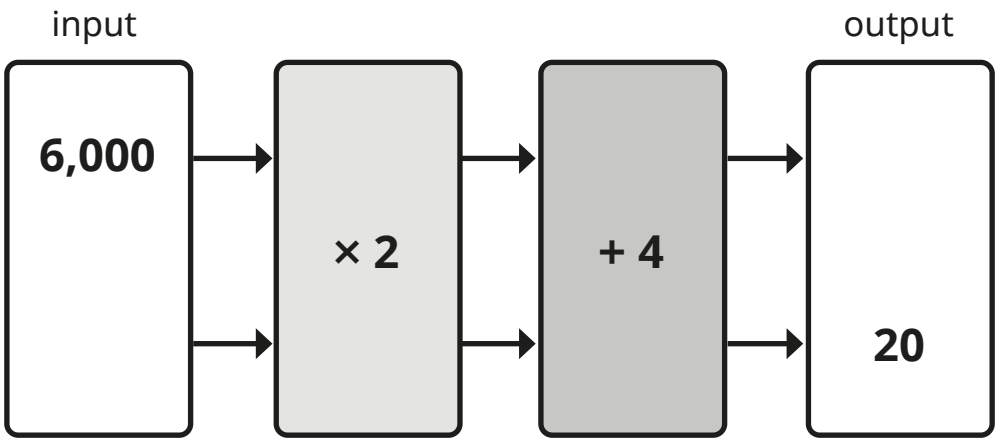

Complete the function machine.

2 marks

© White Rose Education 2022

10 Alex and Tommy are both walking 10 km.

Alex has walked 85% of the way.

Tommy has $\frac{1}{10}$ of the way left to walk.

Who has walked further?

_____

Explain how you know.

1 mark

© White Rose Education 2022

11

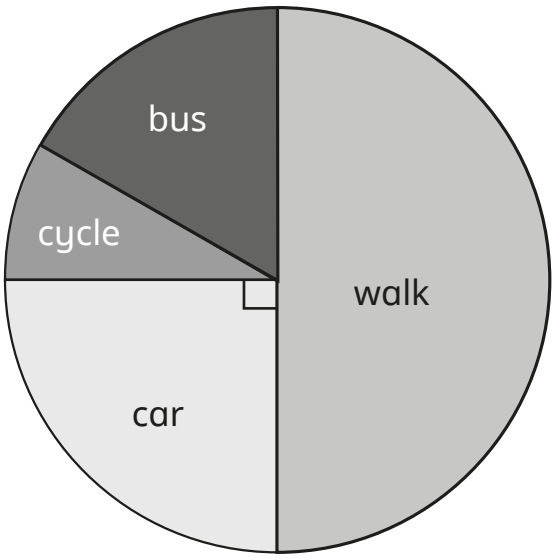

The pie chart shows how 36 children travel to school.

Twice as many children travel by bus as cycle.

How many children cycle to school?

2 marks

© White Rose Education 2022

12 Here are two rectangles.

A

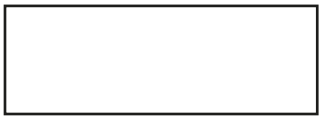

B

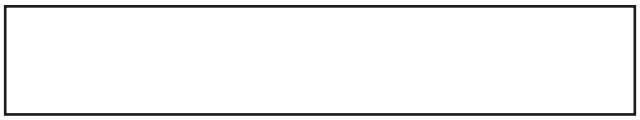

Rectangle A is half the length of rectangle B.

Three copies of rectangle A and one copy of rectangle B are placed end to end.

The total length is 10 cm.

Find the lengths of rectangles A and B.

A = **cm**

B = **cm**

2 marks

© White Rose Education 2022

13 Complete the table.

Fraction	Decimal	Percentage
$\frac{3}{4}$		75%
$\frac{17}{100}$		%

3 marks

14 Fill in the missing number.

$$\frac{14}{42} = \frac{\square}{48}$$

1 mark

© White Rose Education 2022

15

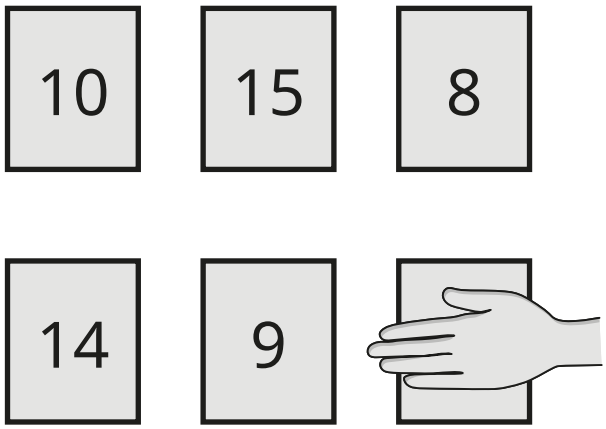

Here are six number cards.

The number of one of the cards is hidden.

The mean of the numbers is 12

What is the value of the hidden number?

2 marks

© White Rose Education 2022

16 Here is a recipe for flapjacks.

Flapjacks (makes 12)

250 g porridge oats

150 g butter

150 g brown sugar

3 tbsp golden syrup

Sam wants to make 30 flapjacks.

How much butter does she need?

g

2 marks

© White Rose Education 2022

17 Write <, > or = to complete the statement.

60% of £30 ◯ 30% of £60

Explain your choice.

1 mark

© White Rose Education 2022

18 One box holds ten packs of pencils.

Each pack contains 24 pencils.

A school needs 2,550 pencils.

How many boxes of pencils does the school need to order?

Show your method

2 marks

© White Rose Education 2022

19

Menu

Pizza	
Hot dog	£4.75
Cheeseburger	£7.00
Drink	£2.50

Dora buys 2 pizzas and a drink.

She pays with a £20 note and receives £4.80 change.

How much does a pizza cost?

Show your method

£

2 marks

© White Rose Education 2022

20

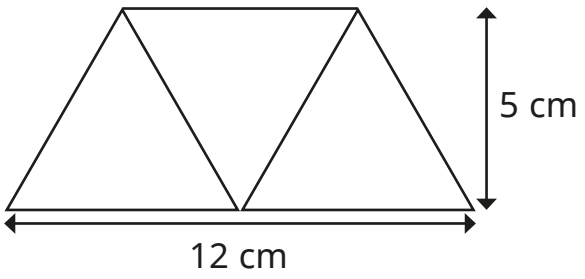

The shape is made from three identical triangles.

Find the area of the shape.

cm²

2 marks

END OF PAPER

© White Rose Education 2022

BLANK PAGE

Please do not write on this page.

© White Rose Education 2022